مذكرة مراجعة للصف الاول الاساسي لمادة الرياضيات

www.almanahj.com

الاسم : .....

الصف :.....

تجميع واعداد المعلمة : منى الدهماني

الساعة

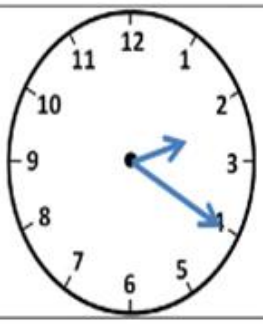

2:20

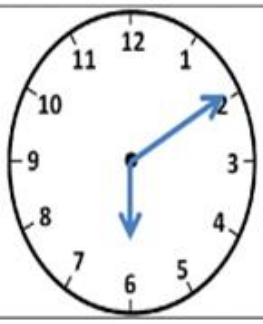

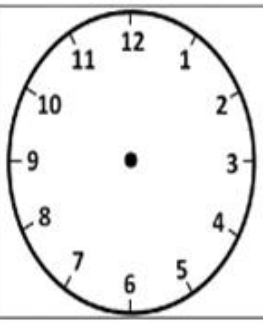

4:30

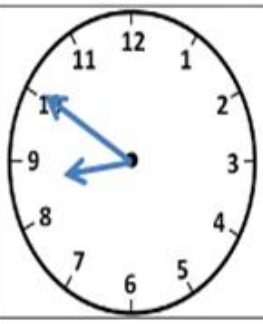

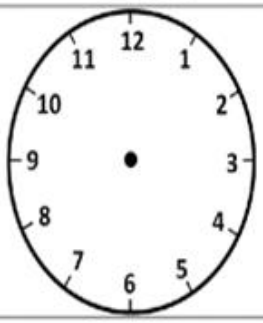

12:30

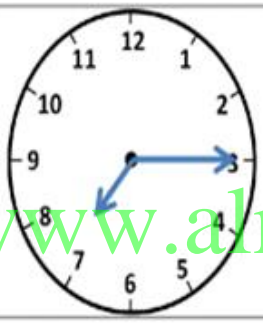

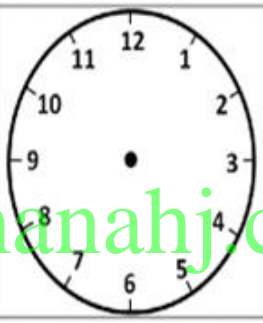

9:30

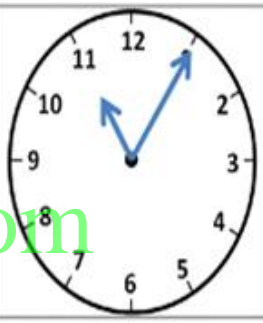

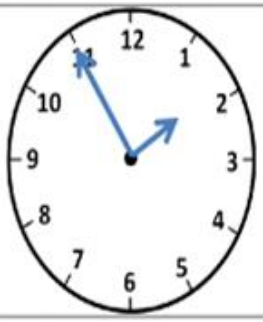

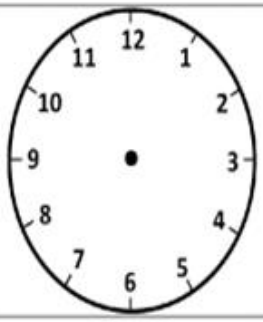

3:30

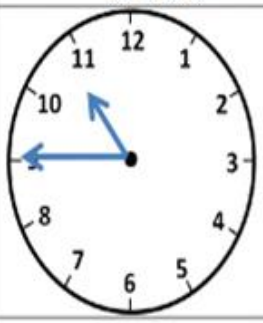

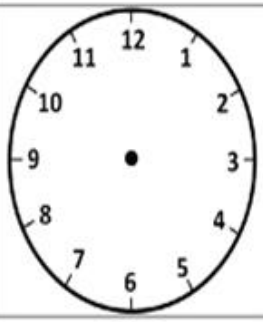

5:00

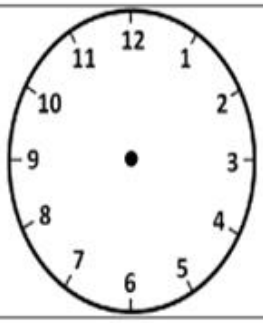

7:30

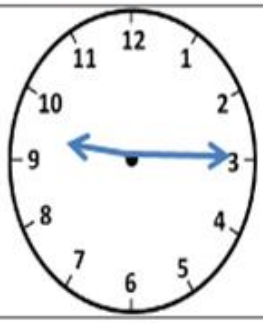

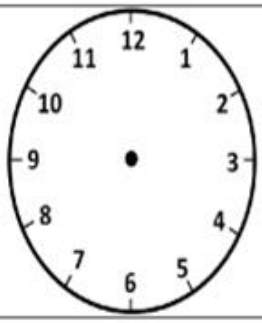

12:00

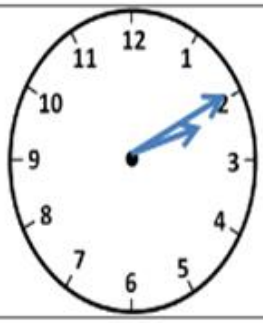

www.almanahj.com

الاشكال ثلاثية الابعاد

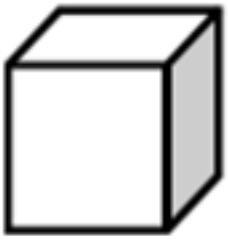

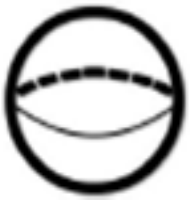

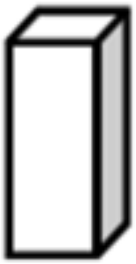

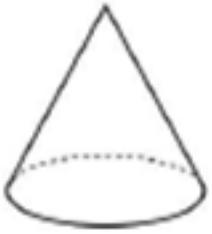

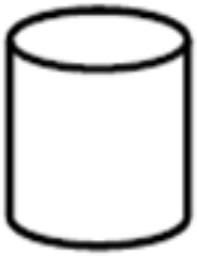

أسطوانة
منشور مستطيل
مخروط
مكعب
كرة

www.almanahj.com

Reading Analog Clocks (J)

Read each time and write it in the space under the clock.

1.

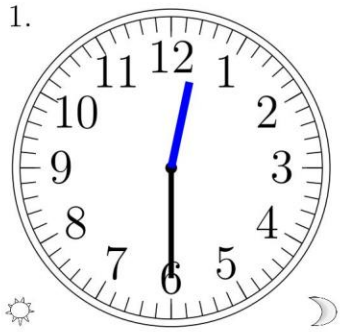

2.

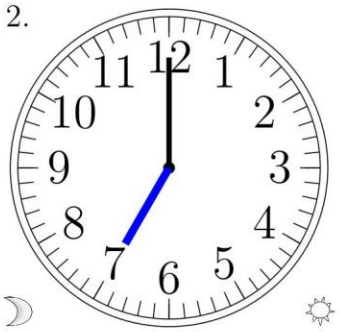

3.

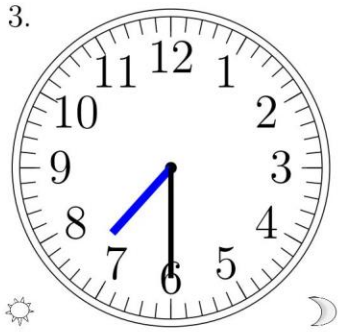

4.

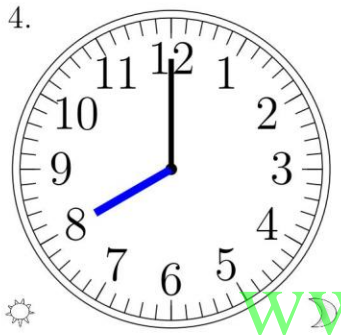

5.

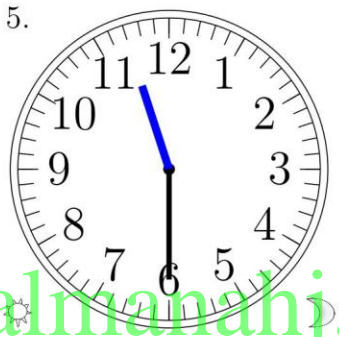

6.

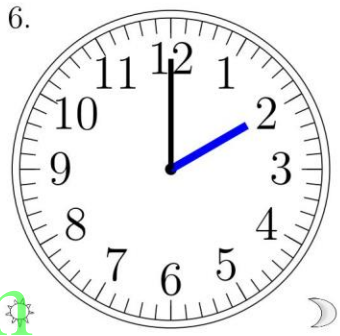

www.almanahj.com

7.

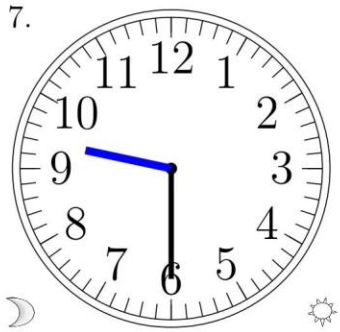

8.

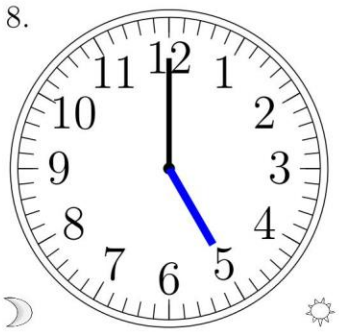

9.

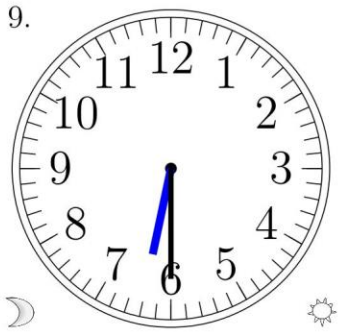

10.

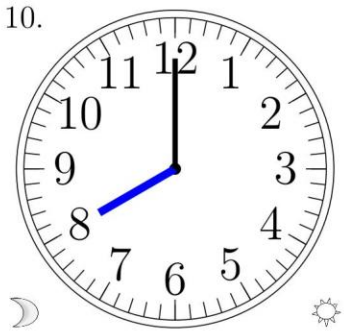

11.

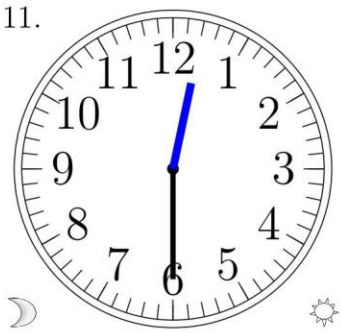

12.

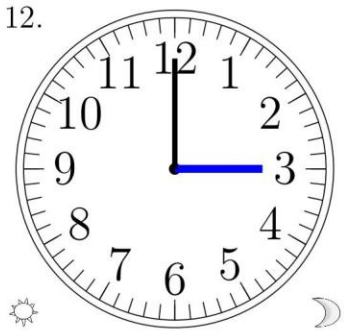

أكمل النمط

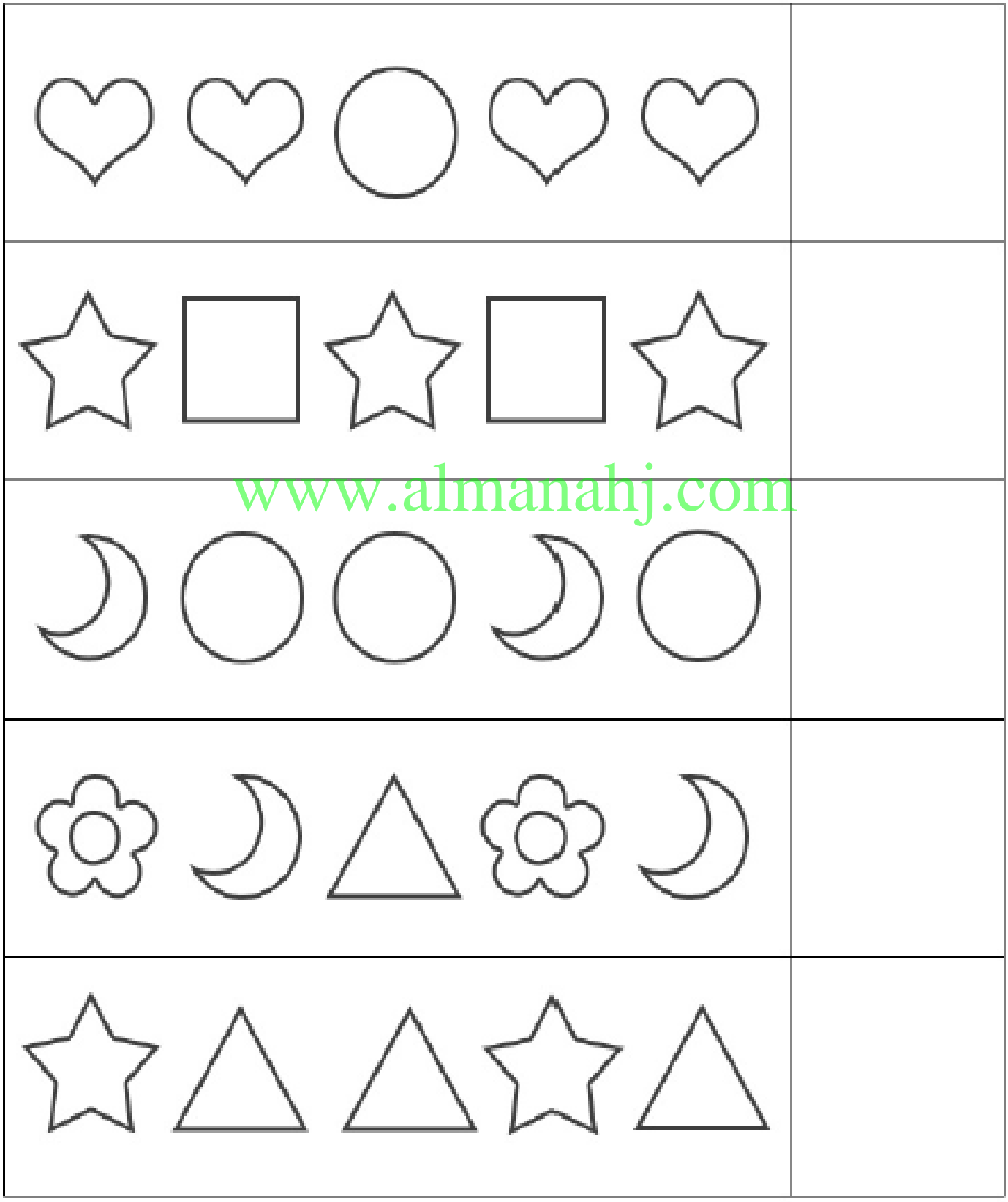

www.almanahj.com

Name _____ Date _____

Read the time below each clock. Draw the hands on the clock to match the time given.

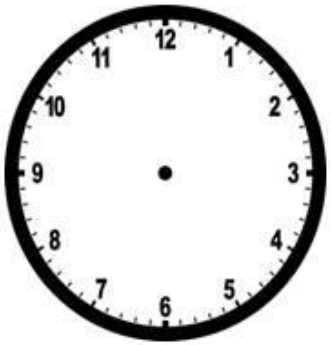

2:30

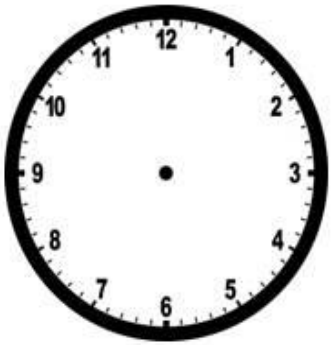

9:00

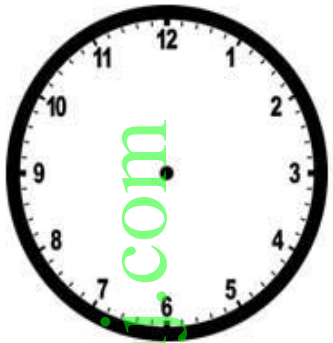

4:00

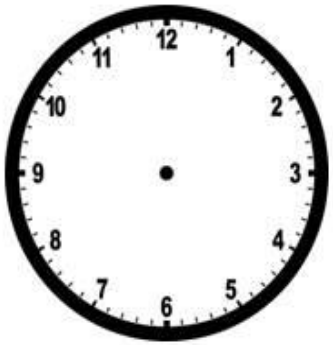

11:30

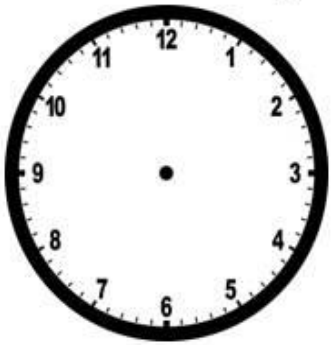

8:30

www.almanah.com

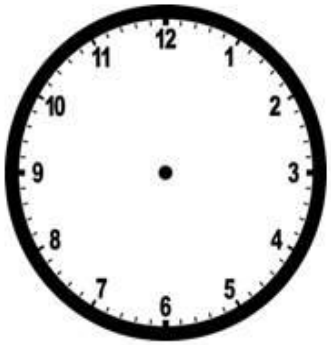

6:00

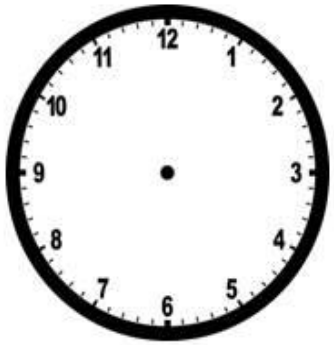

7:30

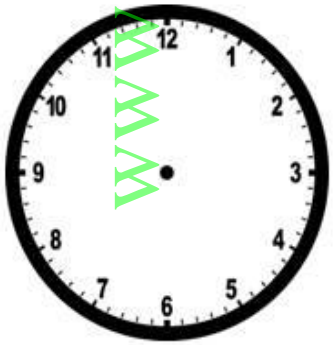

10:30

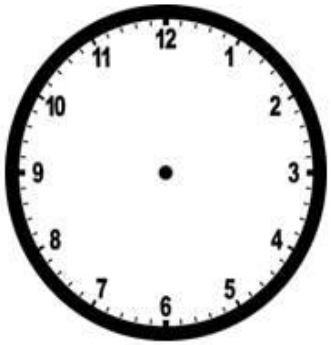

1:00

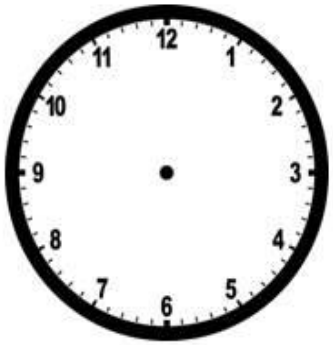

3:00

كم عدد الاضلاع

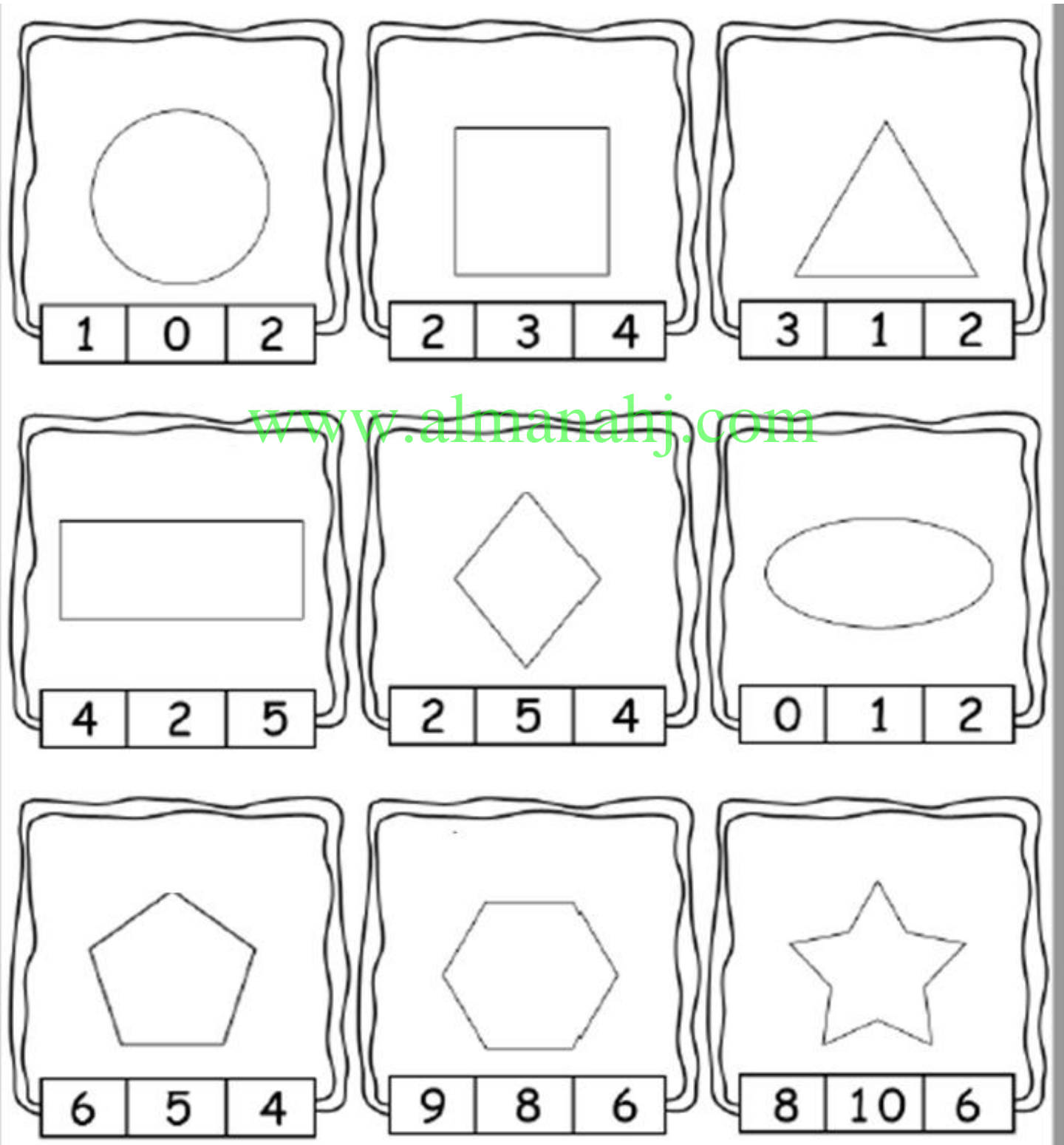

www.almanahj.com

الاشكال الهندسية

صل الاسم بالشكل المناسب :

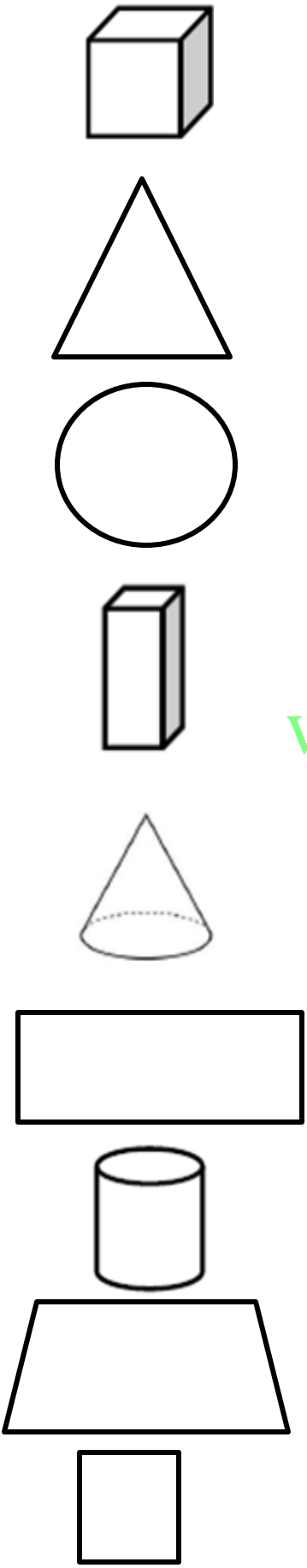

1- أنا شكل ثلاثي لي وجه واحد ورأس واحد
2- أنا شكل ثنائي عدد رؤوسي صفر
3- أنا شكل ثنائي عدد أضلاعي 4 وجميع أضلاعي بنفس الطول
4- أنا شكل ثلاثي متكون من 6 مربعات
5- أنا شكل ثلاثي لي وجهان
6- أنا شكل ثنائي لي ثلاثة أضلاع
7- أنا شكل ثلاثي لي ثمانية رؤوس ووجهي مستطيل
8- أنا شكل ثنائي لي أربعة أضلاع ضلعان لهم نفس الطول
9- انا شكل ثنائي لي أربعة رؤوس ضلعان لهما نفس الطول والضلعان مختلفان

www.almanahj.com

Name _____ Date _____

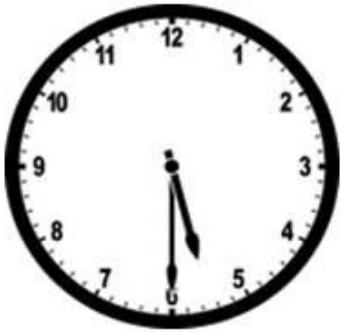

Circle the time below each clock that correctly tells the time.

a. 6:05
b. 5:30
c. 5:06

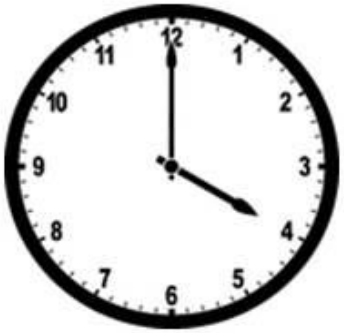

a. 4:60
b. 12:04
c. 4:00

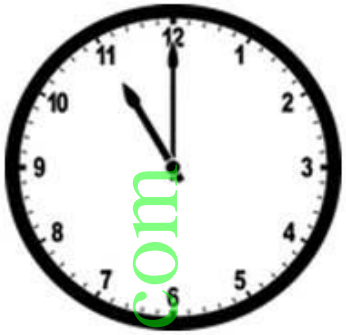

a. 11:00
b. 11:60
c. 12:11

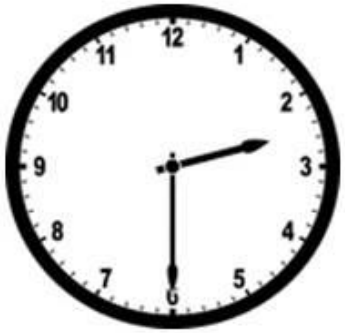

a. 2:06
b. 2:30
c. 6:02

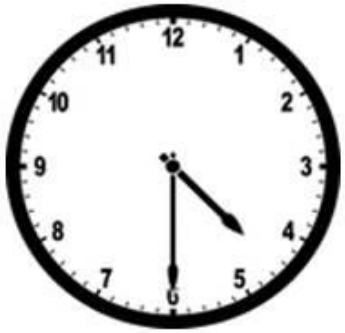

a. 4:30
b. 4:06
c. 6:04

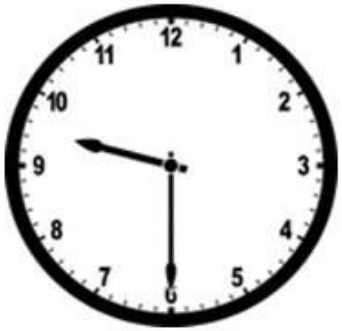

a. 6:09
b. 9:06
c. 6:30

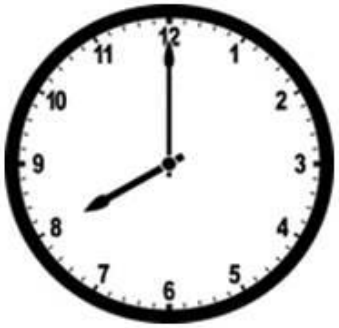

a. 8:00
b. 8:60
c. 12:08

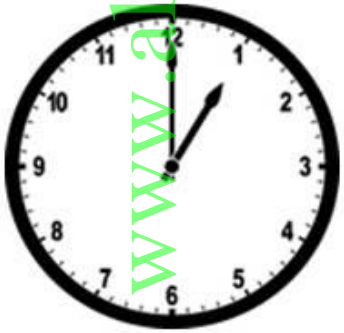

a. 1:00
b. 1:60
c. 12:01

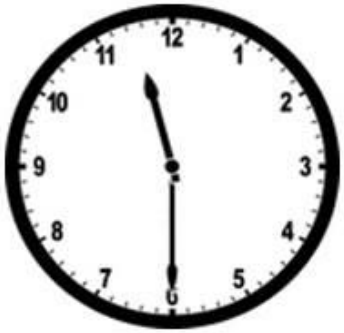

a. 11:30
b. 11:06
c. 6:11

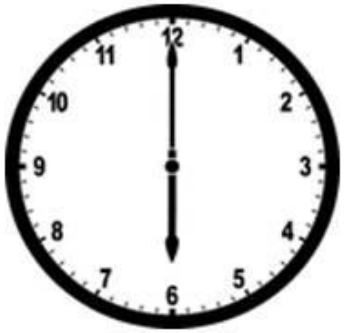

a. 12:30
b. 6:00
c. 6:60

www.almanahj.com

MD 1.3 Tell and write time in hours and half-hours using analog and digital clocks.

اختر الشكل المركب

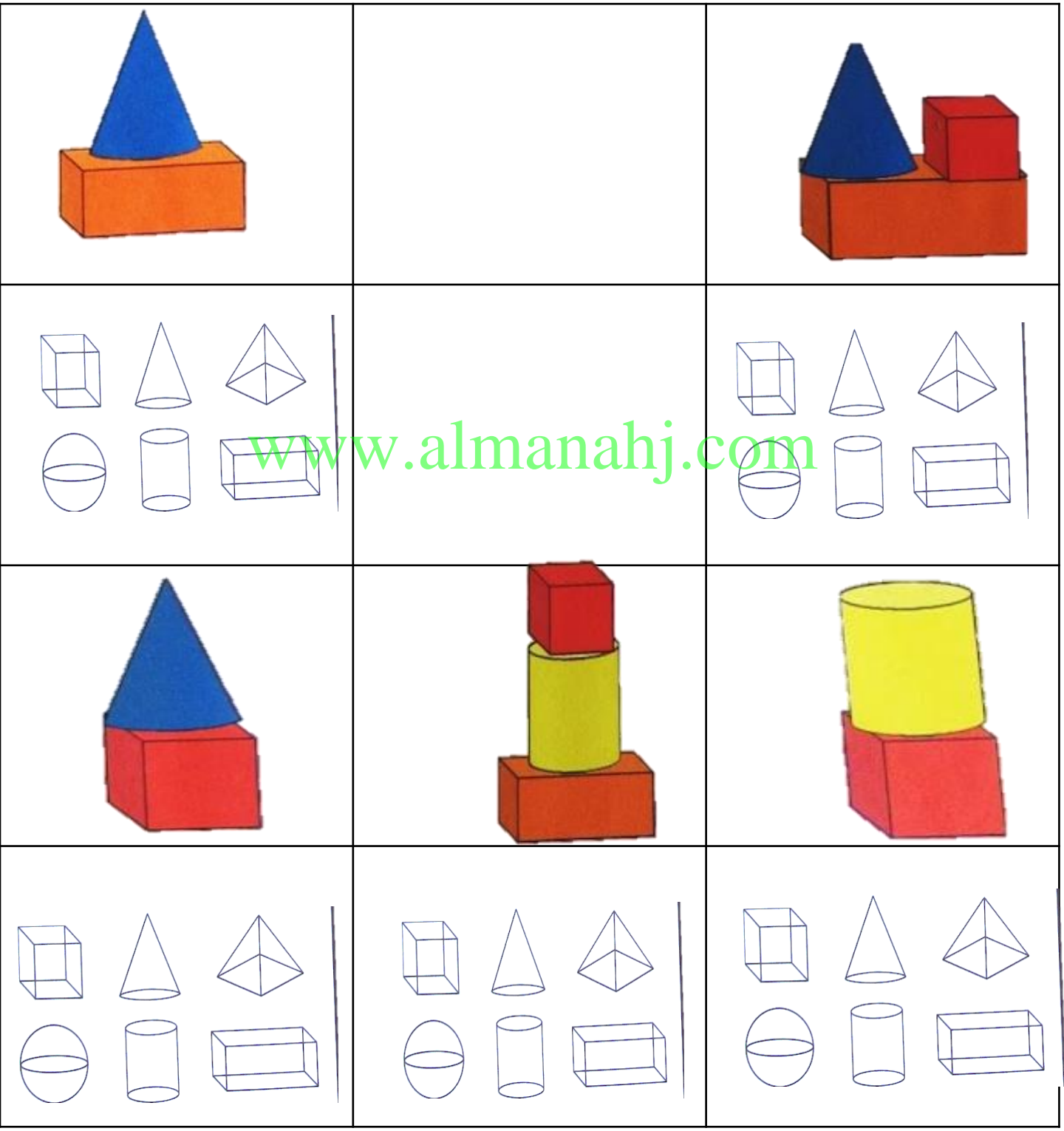

www.almanahj.com

الساعة

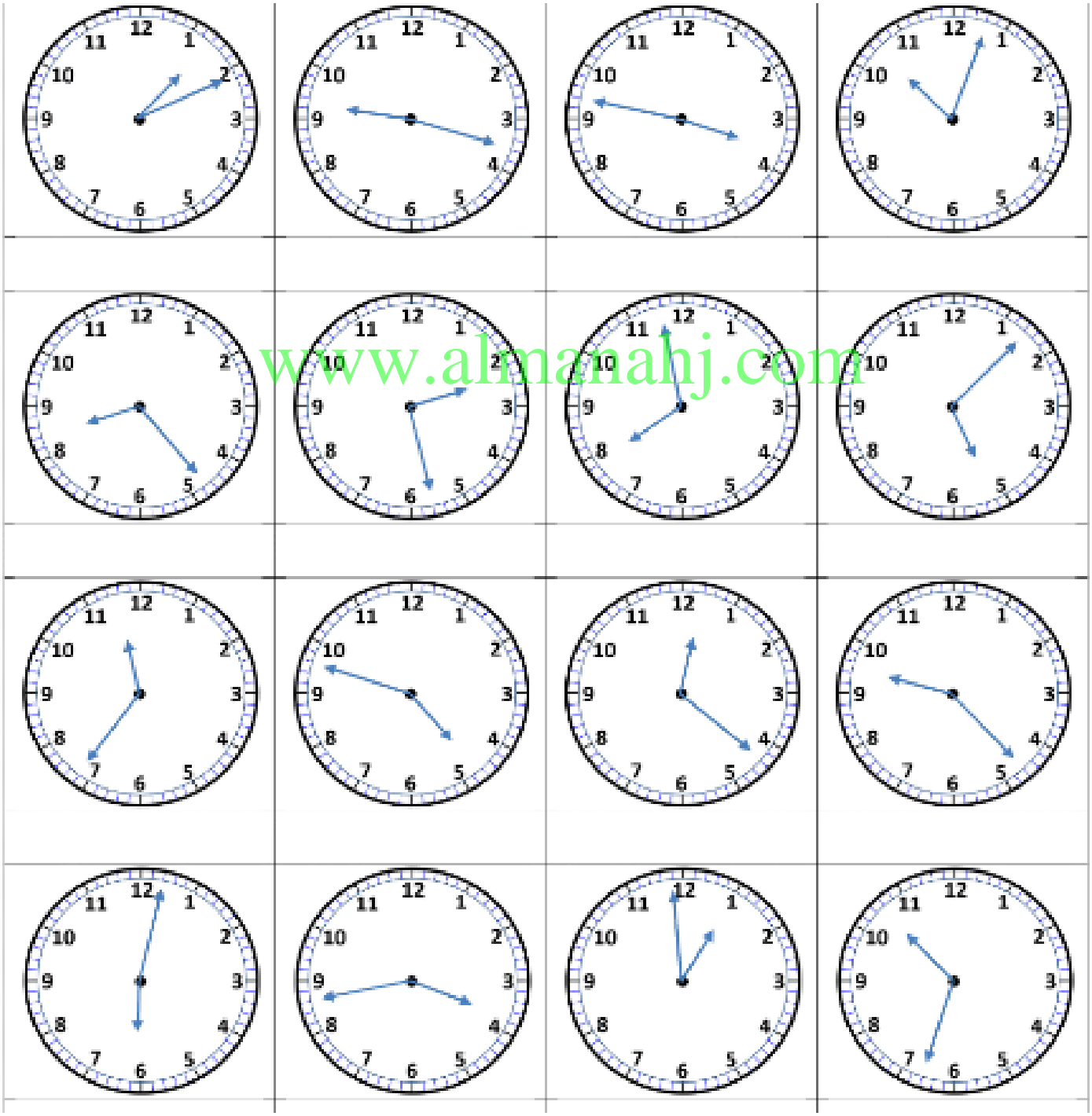

www.almanahj.com

الساعة

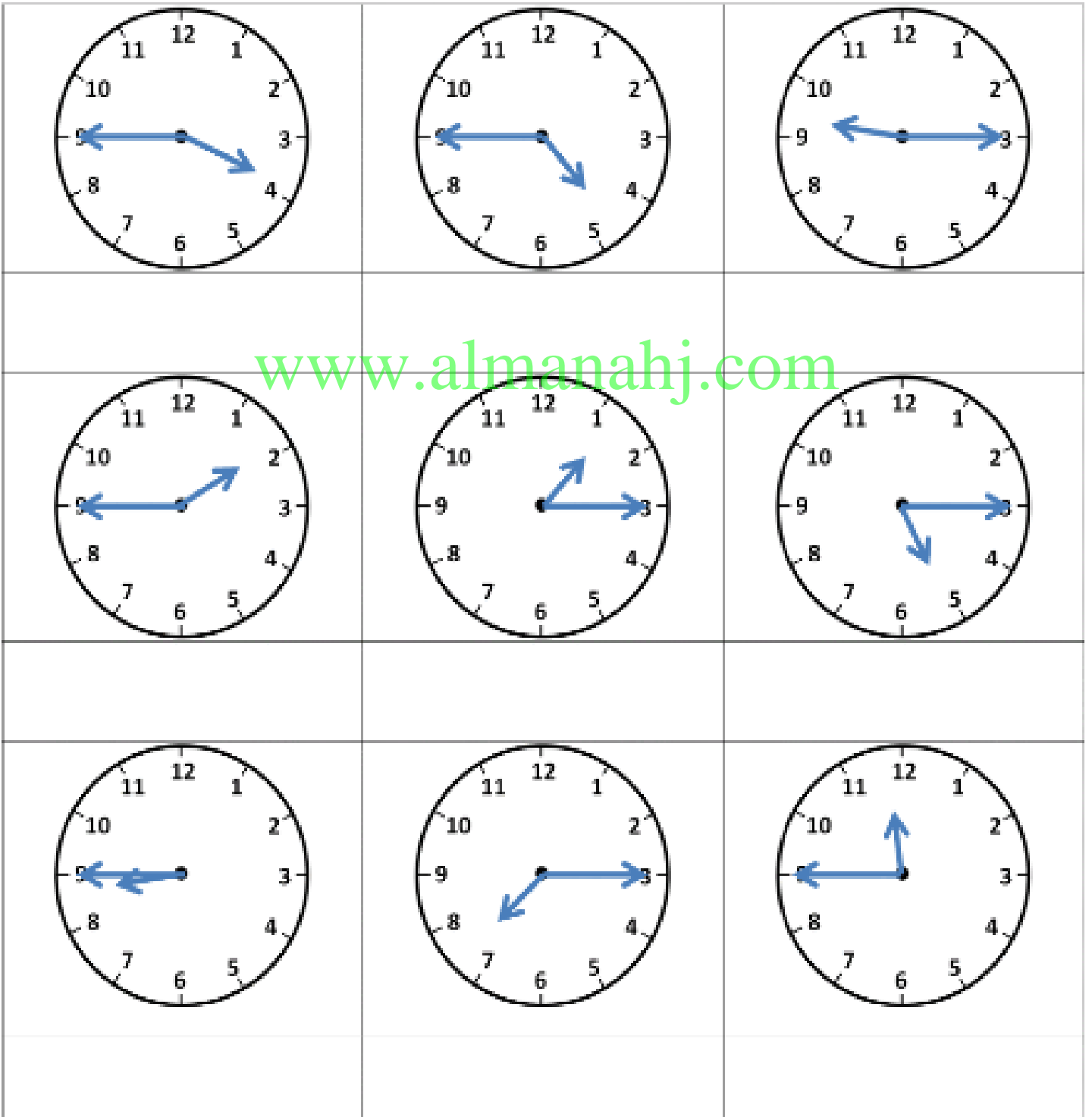

www.almanahj.com

النصف

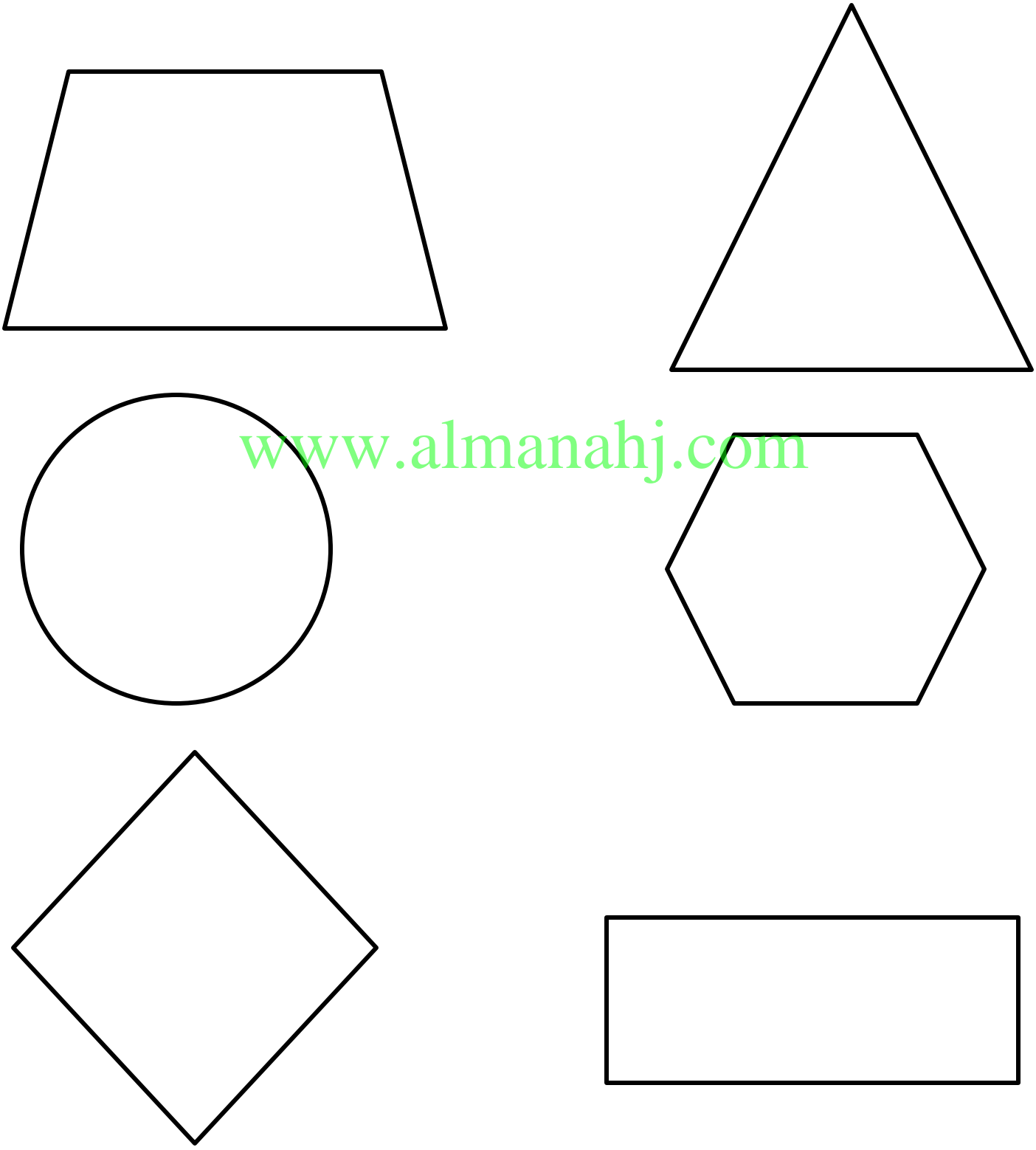

ارسم خطا مستقيما ينصف الاشكال التالية الى نصفين متساويين

www.almanahj.com

ارسم النصف الناقص

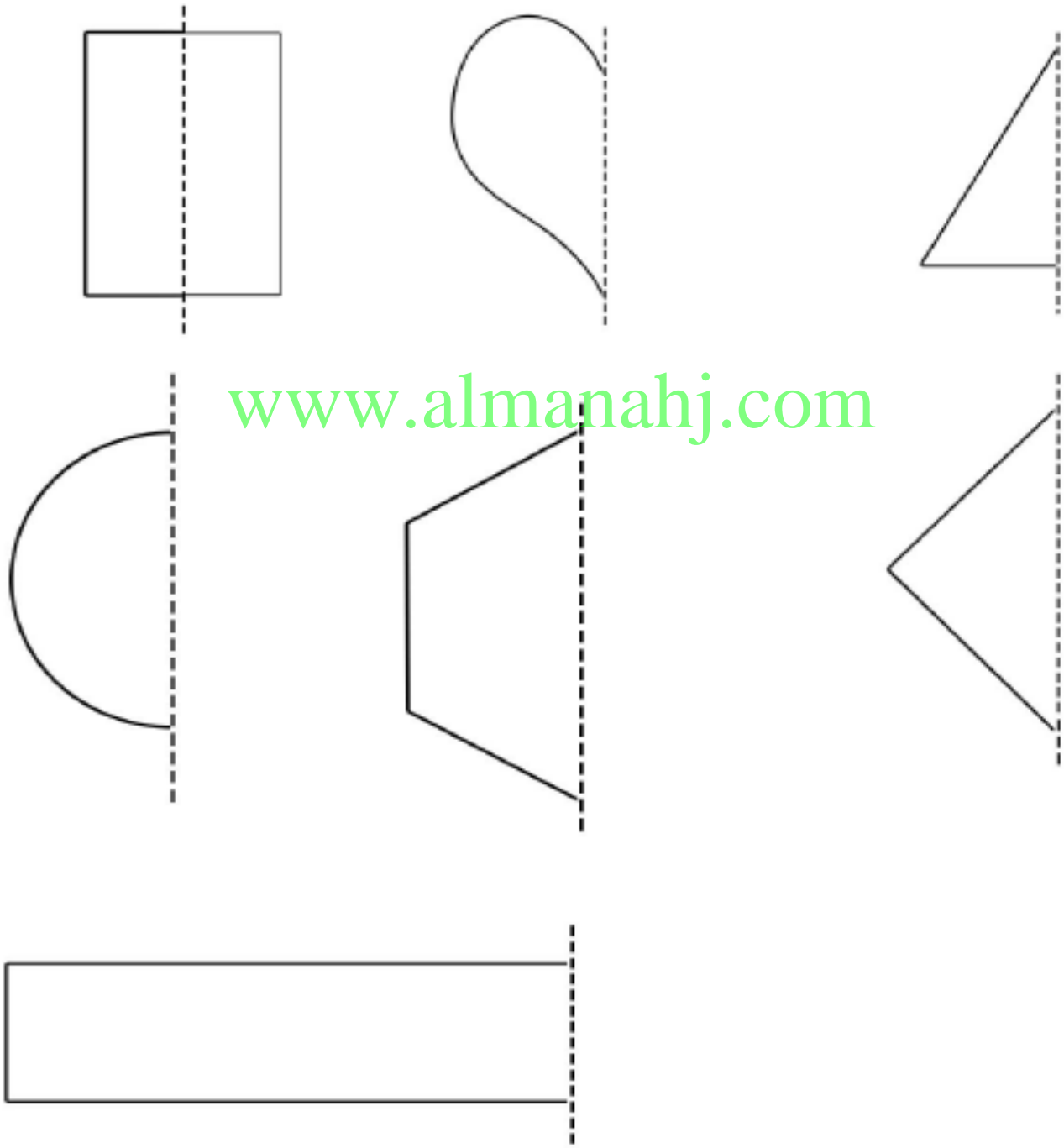

www.almanahj.com

الساعة

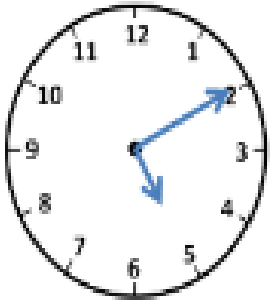

7:40

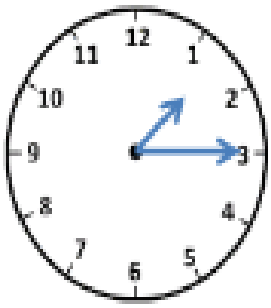

1:15

6:05

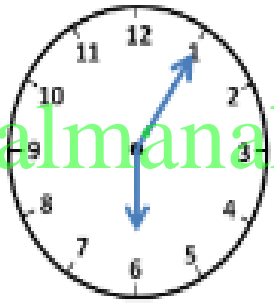

www.almanahj.com

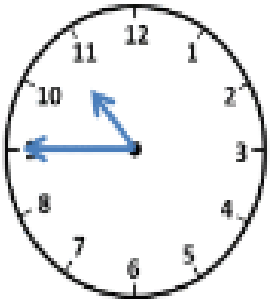

5:10

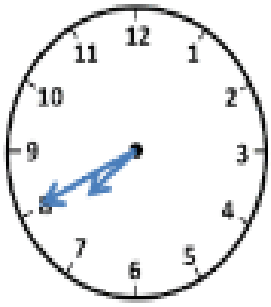

8:20

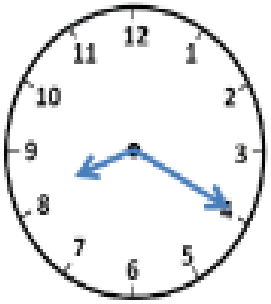

10:45

Match the time

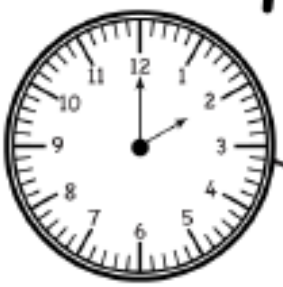

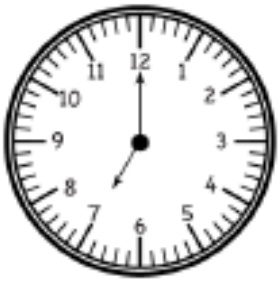

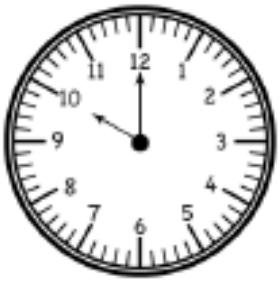

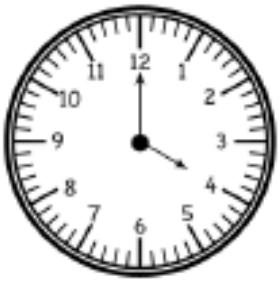

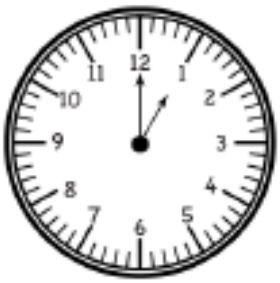

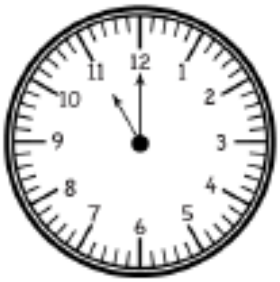

11:00

2:00

4:00

1:00

10:00

7:00

www.almanahj.com

الاشكال ثلاثية الابعاد

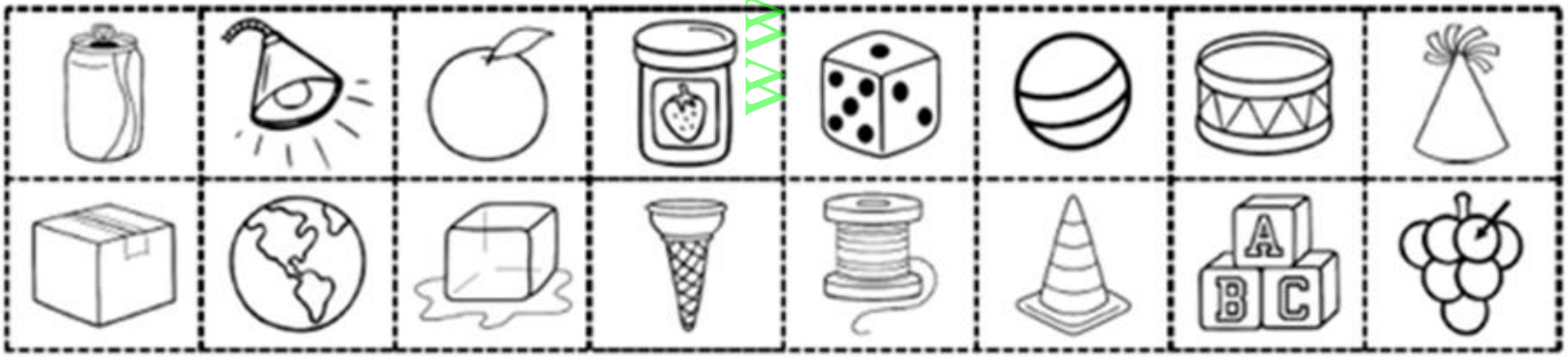

كرة	وجهان دائريان	وجه مربع	وجه دائري

www.almanahj.com

الساعة

1.

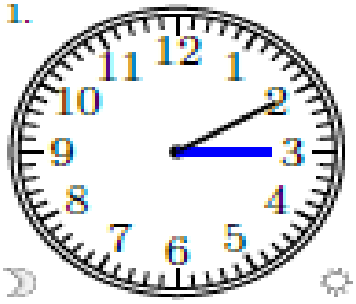

2.

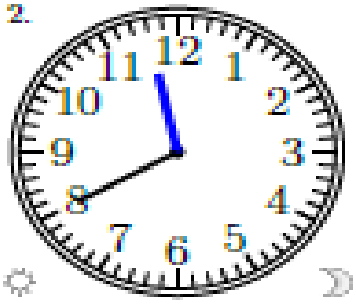

3.

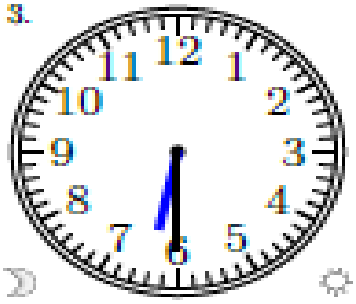

4.

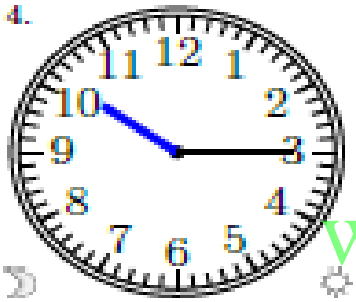

5.

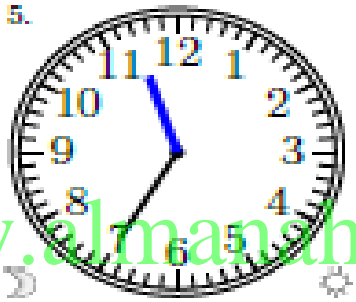

6.

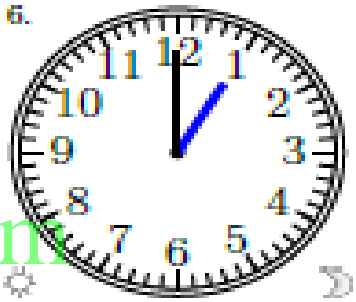

www.almanahj.com

7.

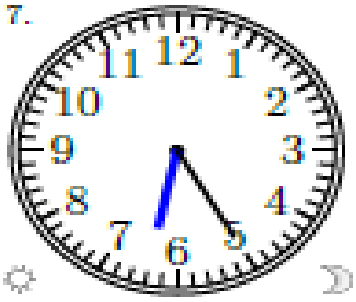

8.

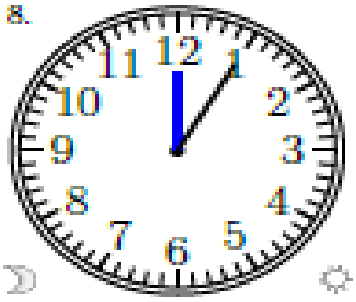

9.

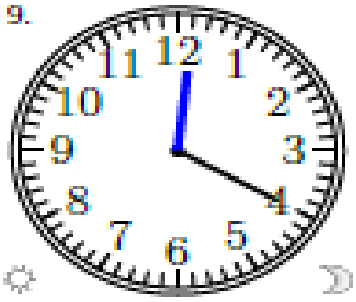

10.

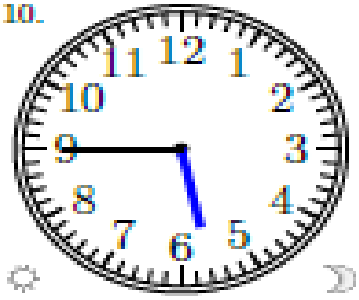

11.

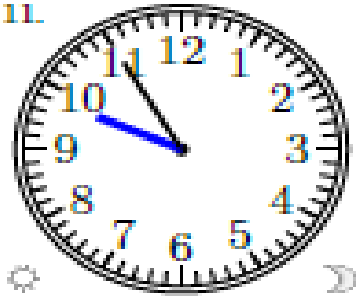

12.

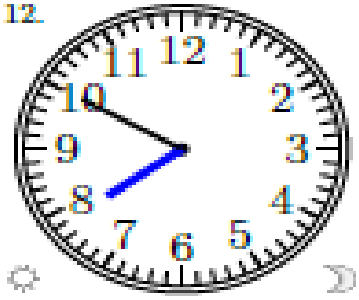

الاشكال المركبة

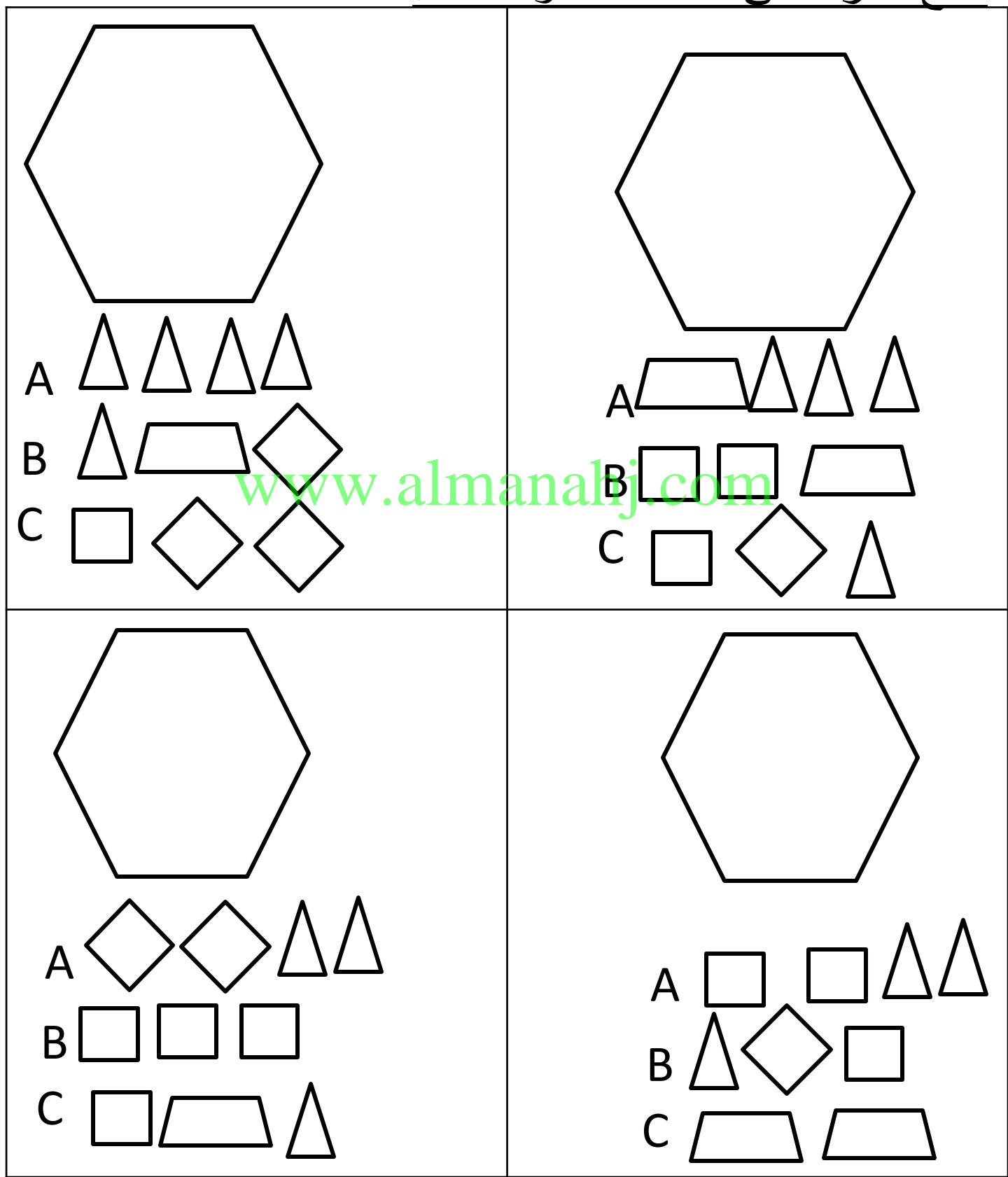

ضع دائرة على الشكل المكونه منه :

www.almanahj.com

الاشكال المركبة

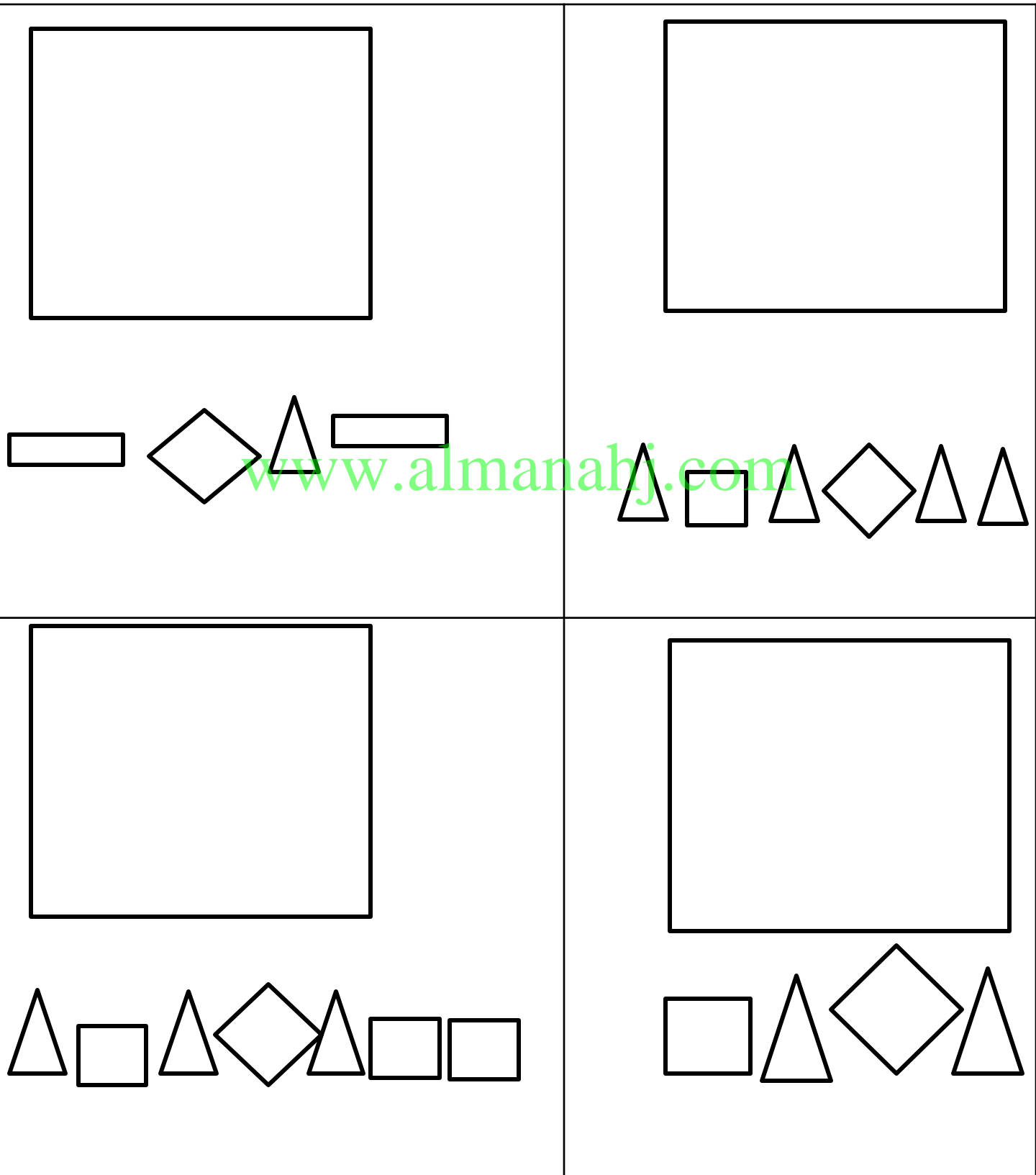

ضع دائرة على الشكل المكونه منه :

www.almanahj.com

اربعة أجزاء متساوية

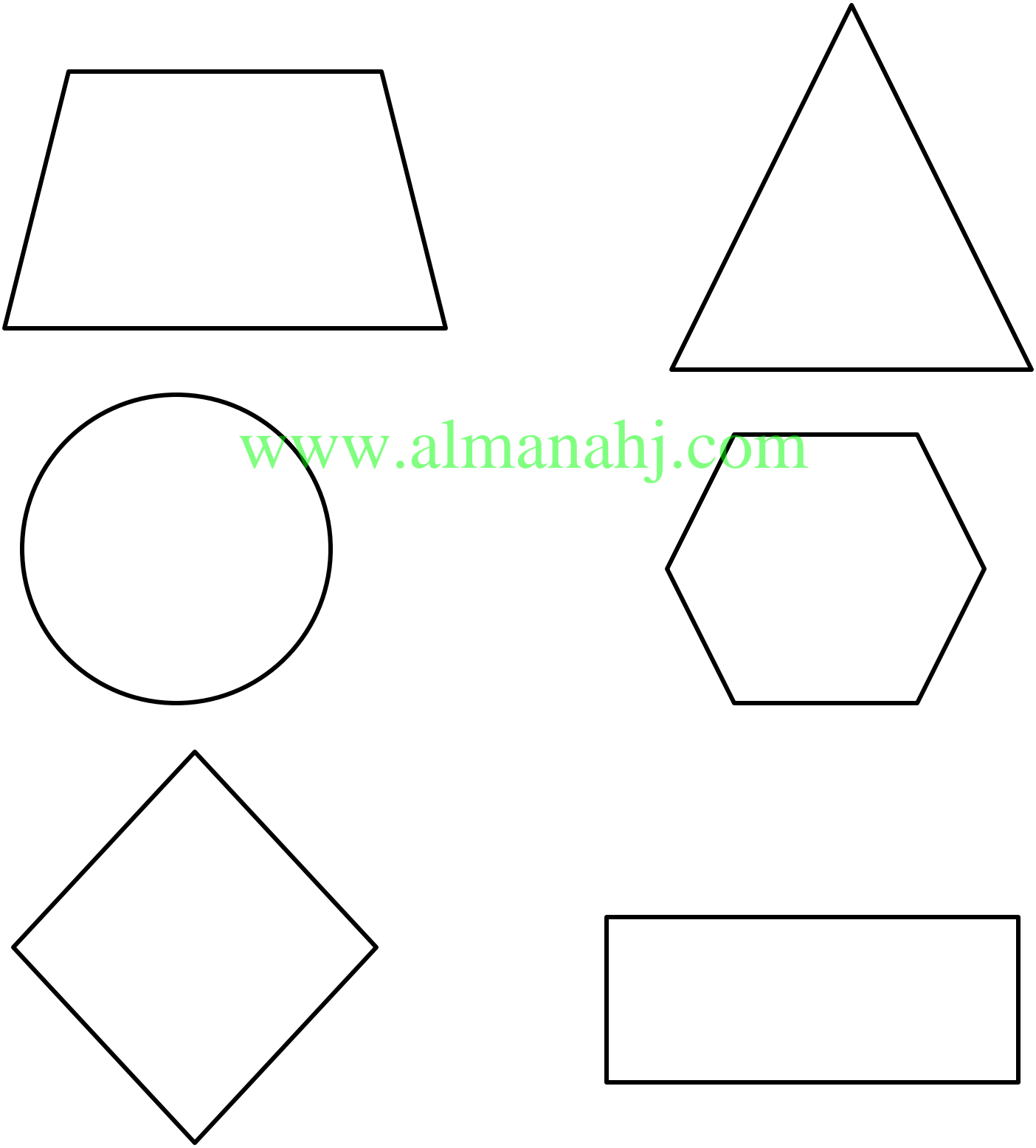

ارسم خطا مستقيما يقسم الاشكال التالية الى أربعة أقسام متساوية

www.almanahj.com

الساعة

1.

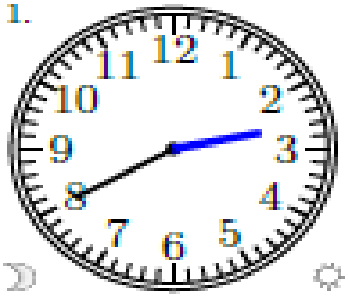

2.

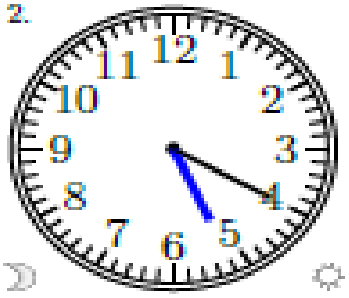

3.

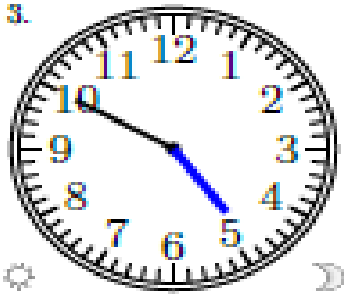

4.

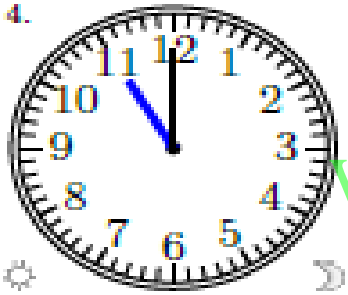

5.

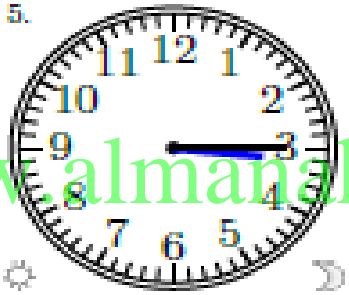

6.

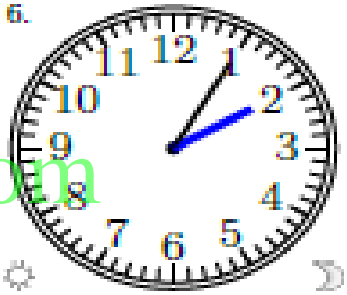

www.almanahj.com

7.

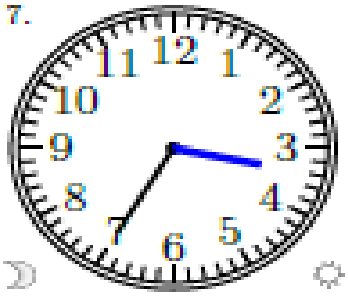

8.

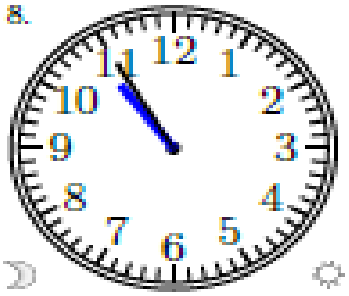

9.

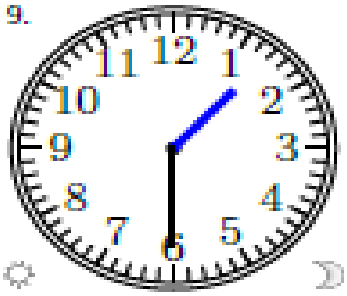

10.

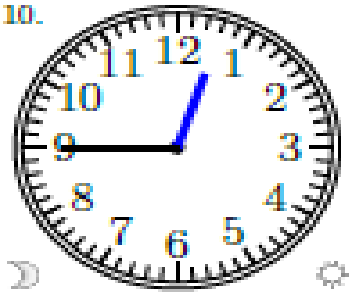

11.

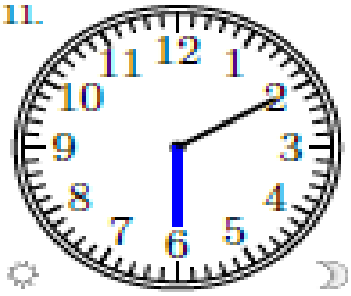

12.

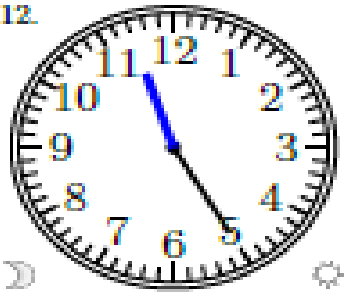

Draw the time shown on each clock.

1.

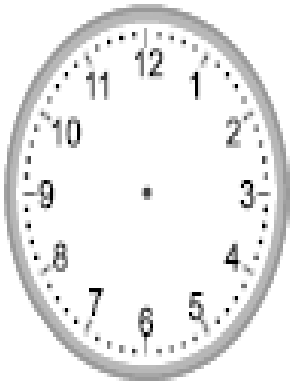

4:00

2.

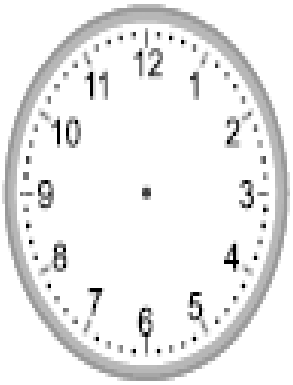

2:00

3.

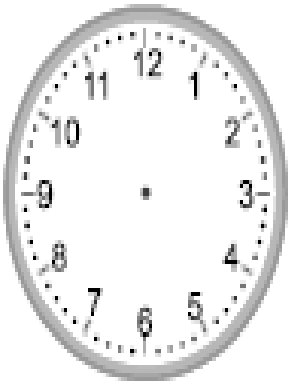

11:00

4.

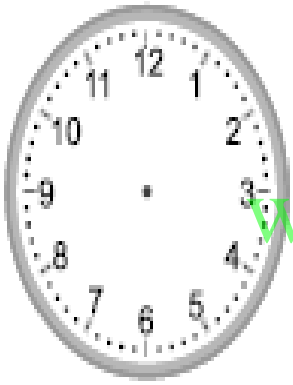

12:00

5.

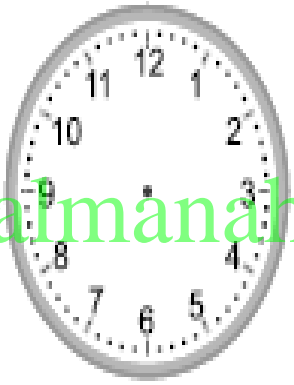

1:00

6.

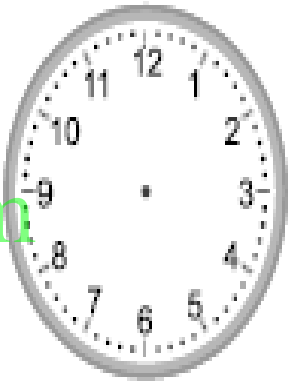

8:00

7.

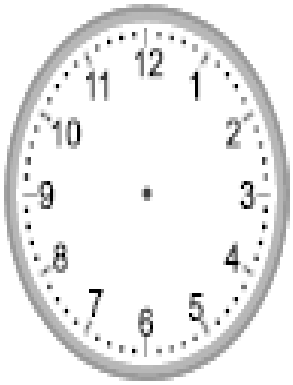

10:00

8.

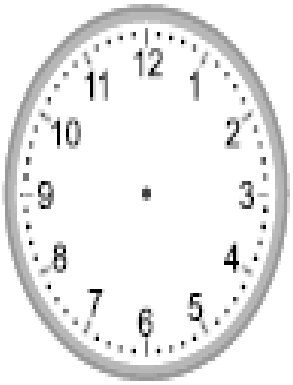

3:00

9.

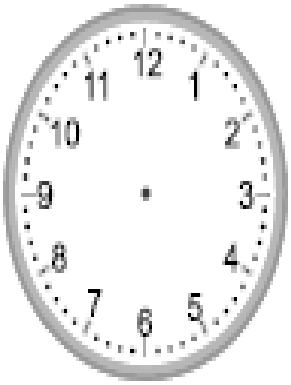

9:00

www.almanahj.com

Write the time below each clock.

1.

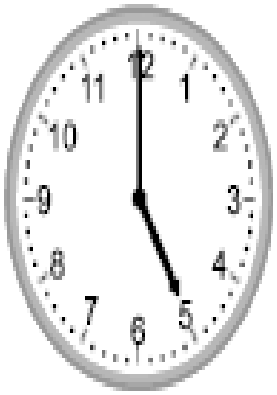

2.

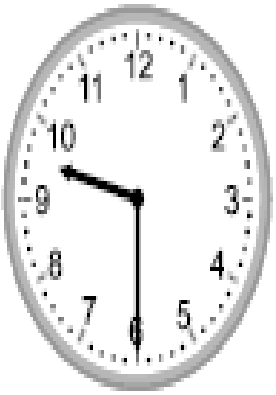

3.

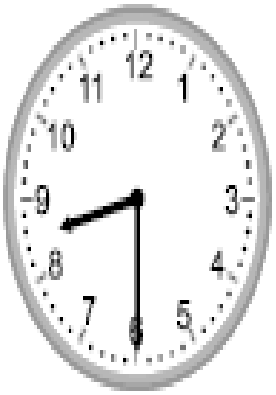

4.

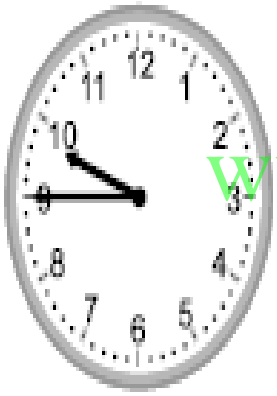

5.

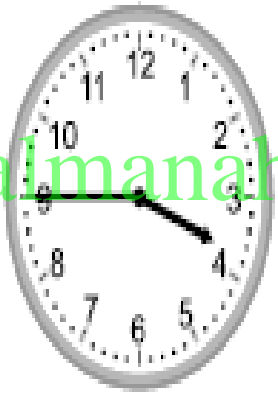

6.

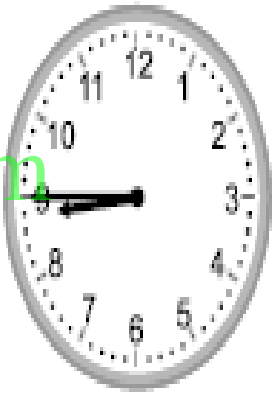

www.almanahj.com

7.

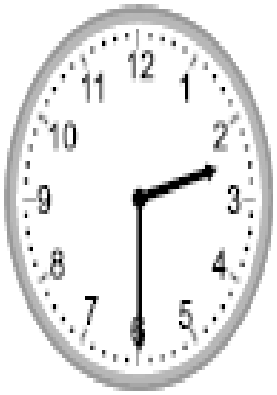

8.

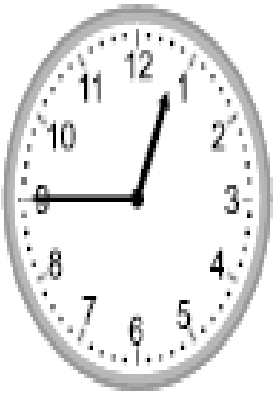

9.

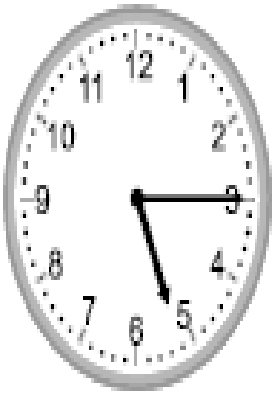